CAT TESTING

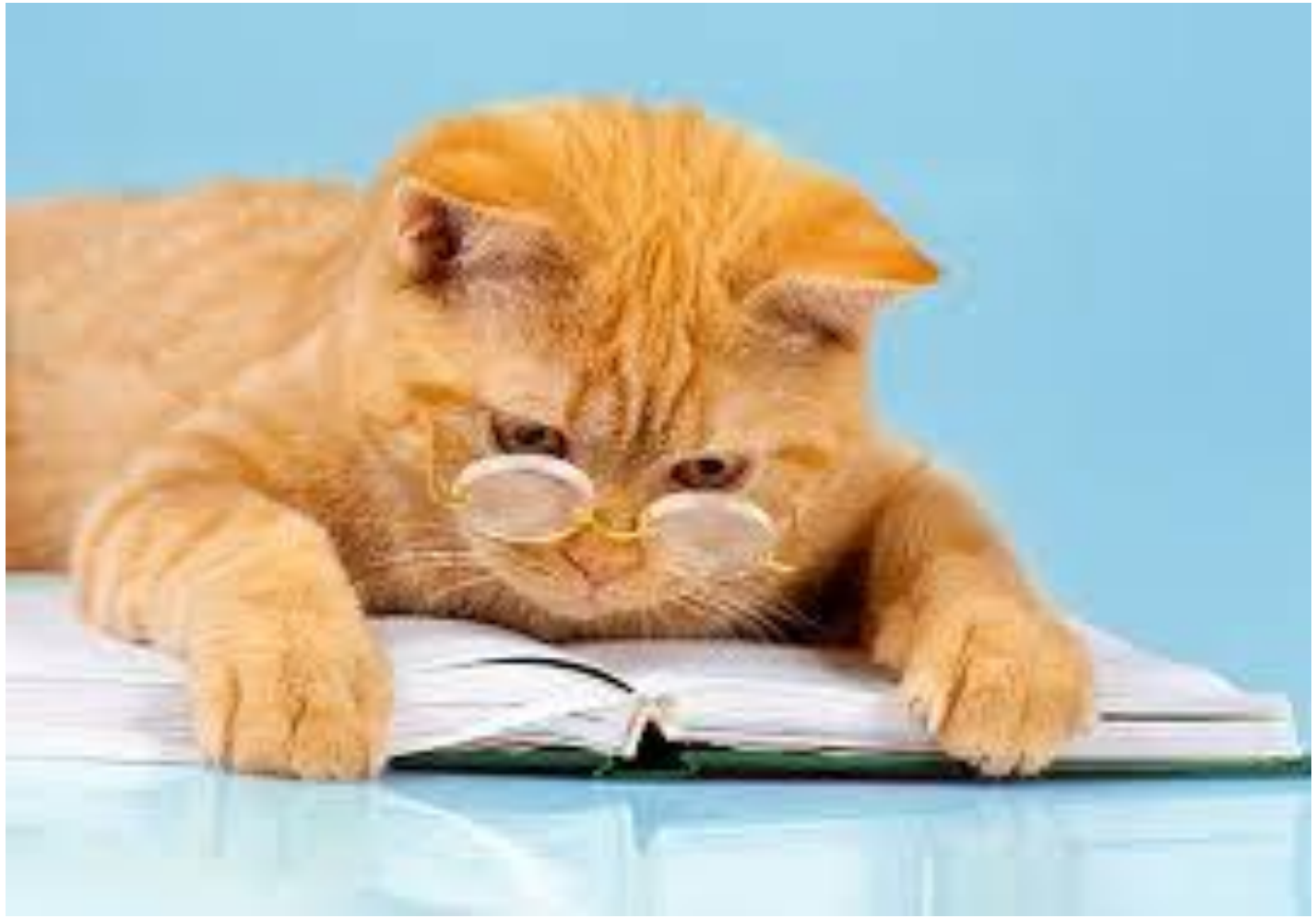

What are they?

We are arranging for you to do some CAT testing (cognitive ability).

These are **online** Tests which you **CANNOT prepare for**.

You do **not need to worry** about these, they are there to help us understand how you learn.

You will not get any results back or test scores shared, they are for us to use.

You will do 3 tests and a reading test (**4 tests in 4 different lessons**).

doubtful confusing vague

A false B hidden C insecure D uncertain E fearful

Some questions are all about WORDS – in this example you are given 3 WORDS.
Pick the word which means the same as the first 3 words.

The answer is D as these first 3 words all mean the same as being uncertain.

blue → colour : socks →

A clothing **B** feet **C** shoes **D** pair **E** wear

Some questions are all about WORDS – in this example you are given
Blue to colour and then the word sock to….

The answer is clothing – Blue is a colour and socks are clothing

[5 → 13] [11 → 19] [6 → ?] A 9 B 12 C 14 D 16 E 18

Some questions are all about NUMBERS

In this example you are given: 5 – 13, 11 – 19

So what does 6 go to out of the choices?

Can you see a pattern in 5 – 13 and 11- 19 which you can apply and pick a number from the choices.

The answer is C- 14.

This is because the gap between 5 and 13 is 8 and the gap between 11 and 19 is also 8.

If we add 8 to 6 we get 14 (answer C)

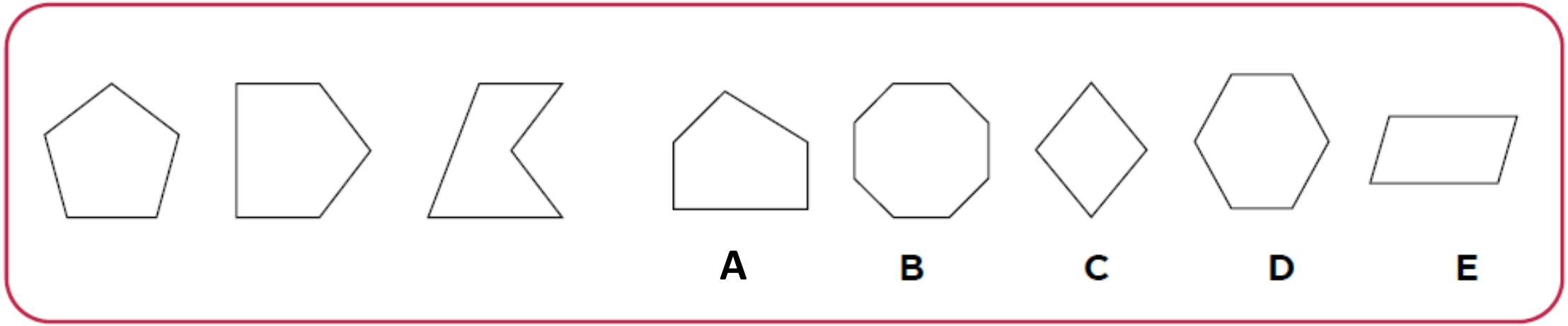

Some questions are all about shapes and patterns – in this example you are given 3 shapes and you have to find the shape which matches out of the choices given.

In this question the answer is A. This is because the first 3 shapes all have 5 sides, as does A.

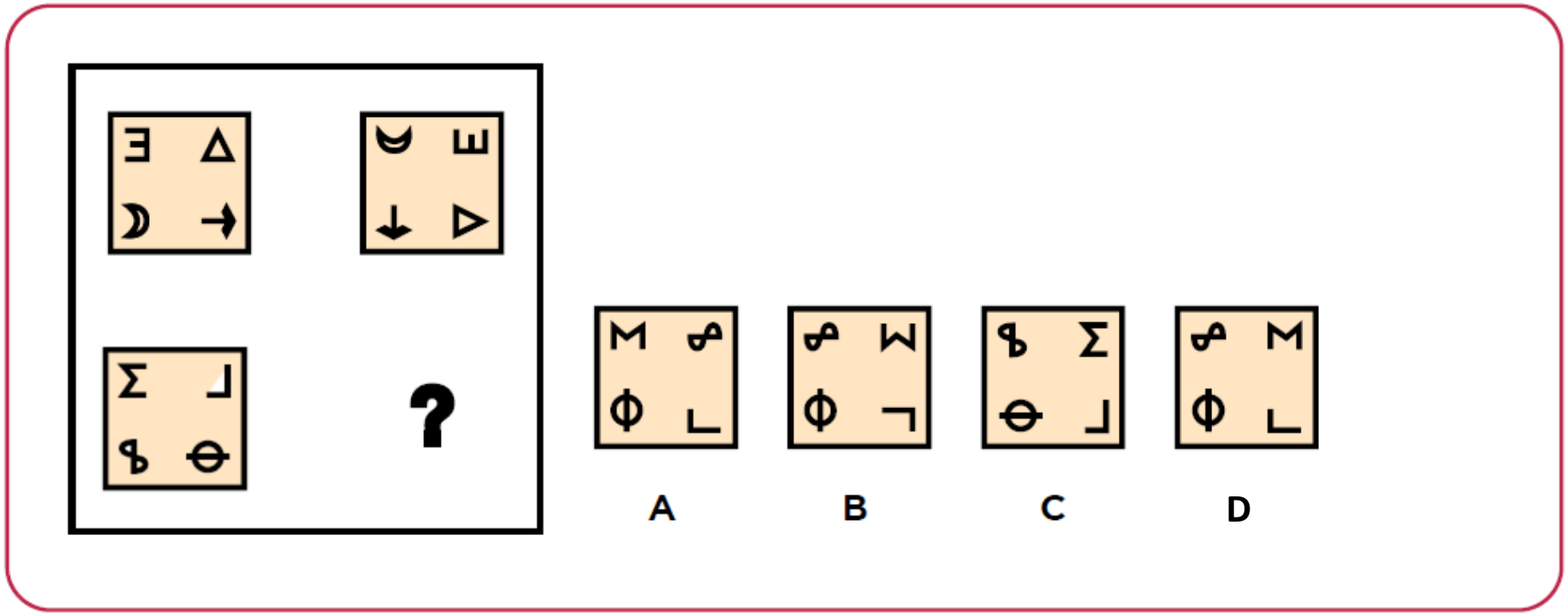

Some questions are all about shapes and patterns – in this example you are given 2 shapes at the top. Can you see what has changed between these 2 shapes.

So if we do the same to the next shape what is the answer?

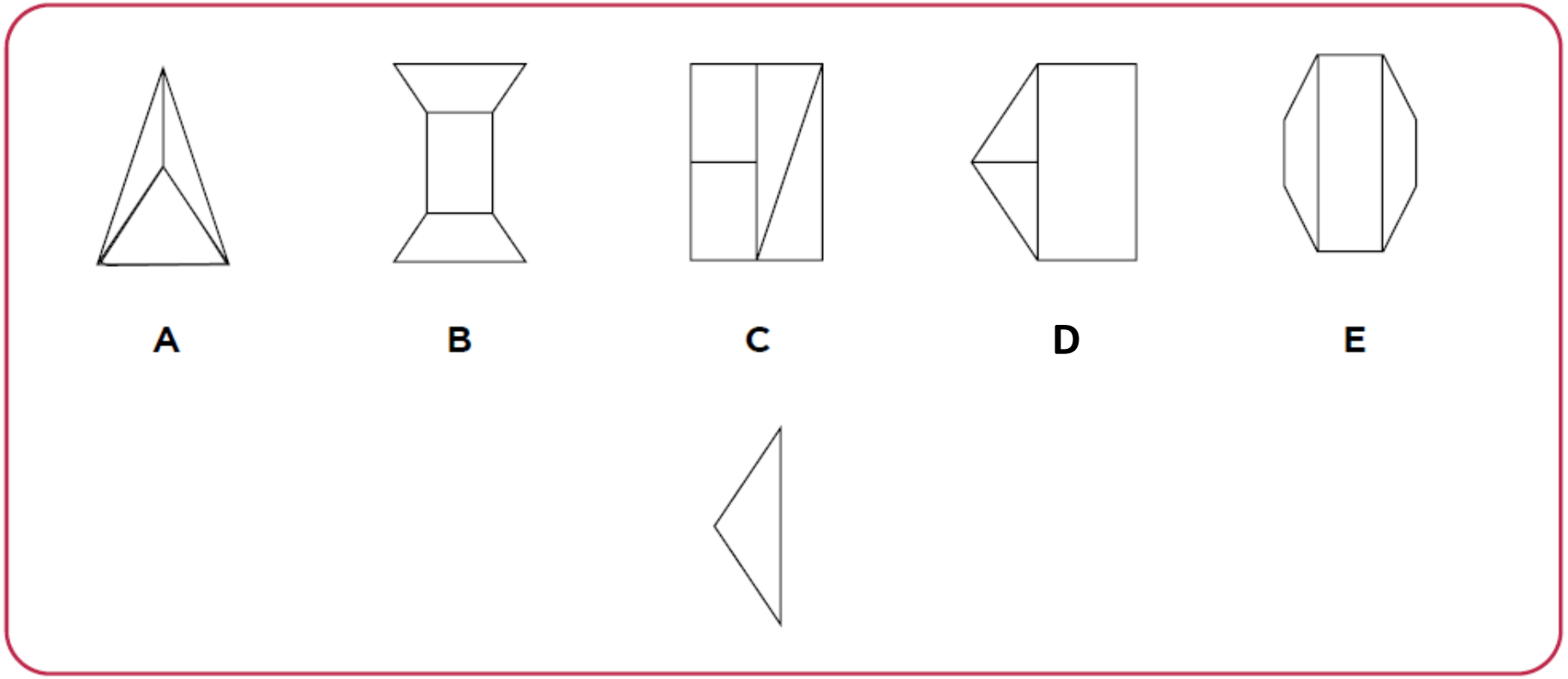

In this question which of the shapes above the shape contain the same shape in it!

The answer is D as it has the triangle hidden within it.

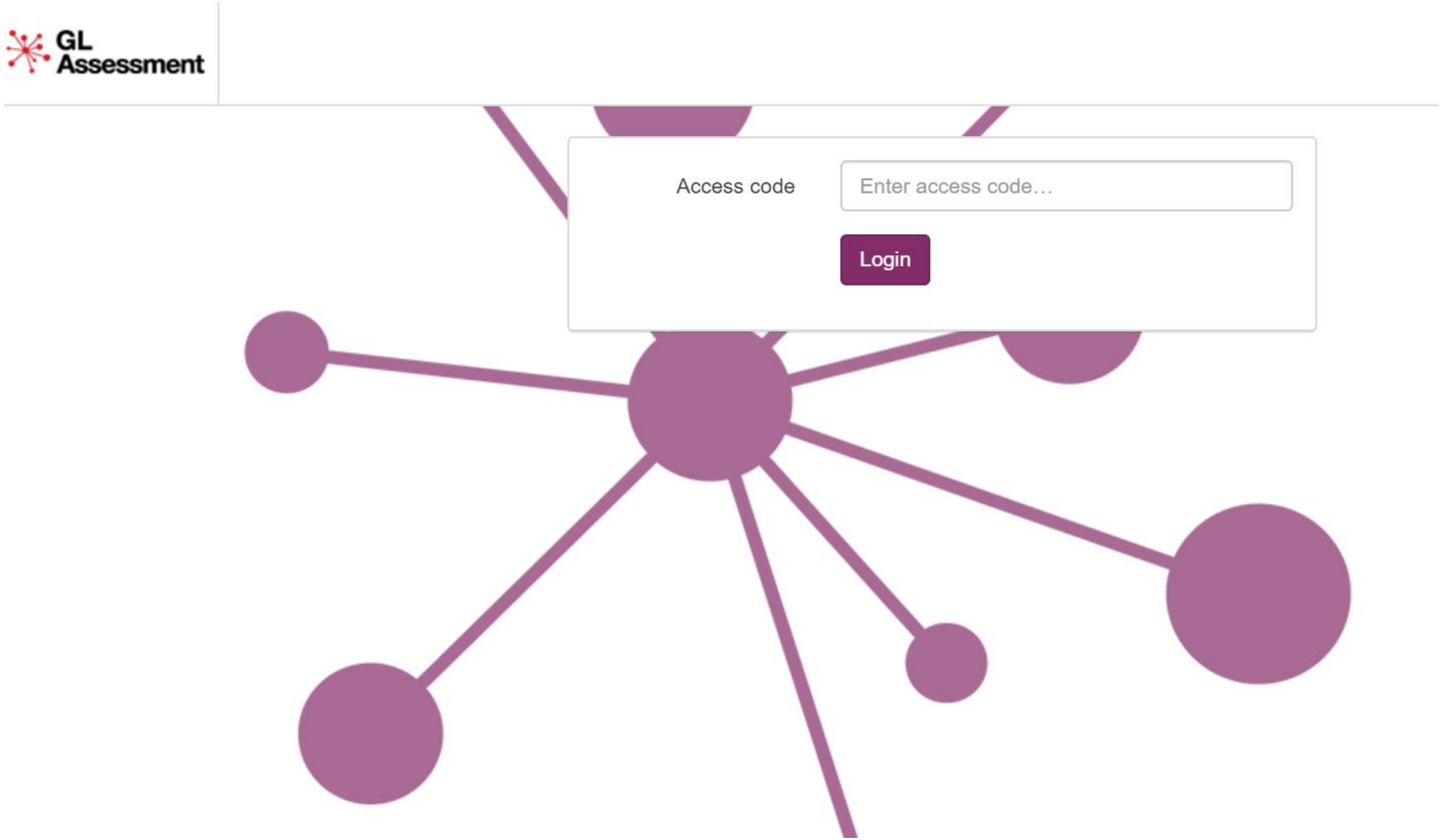

You will be given an individual number and code by the teacher who takes you to the ICT room. When you get to the webpage type it in.

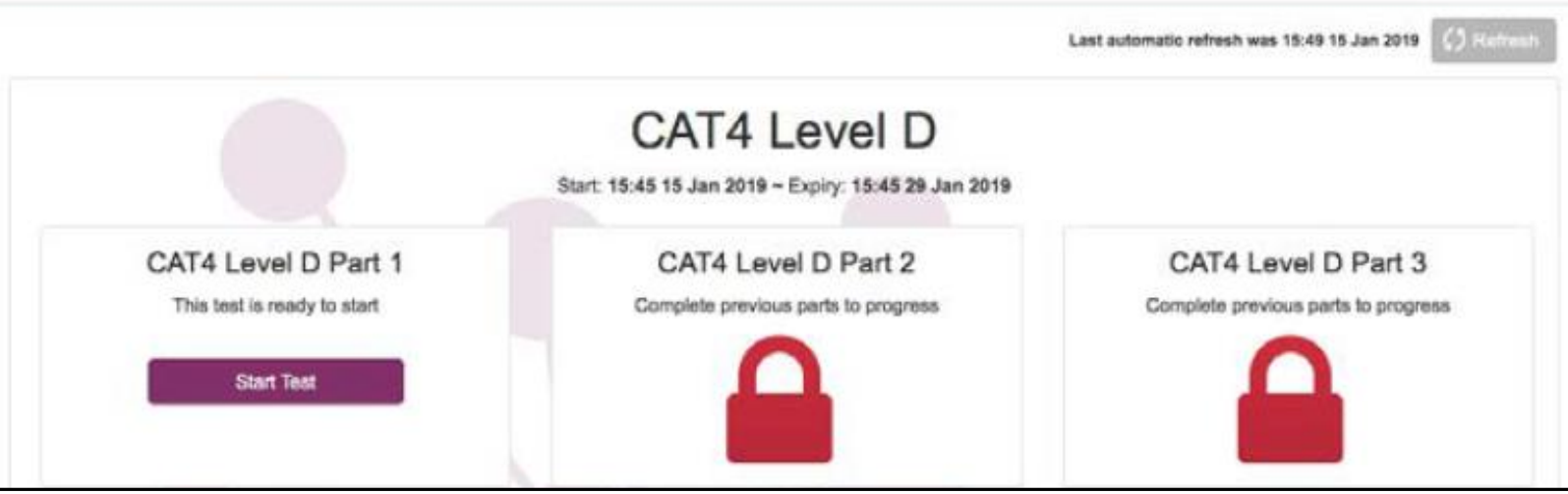

Once you have logged in you will start a test by clicking on the one which is unlocked. You will work through the **3 tests in 3 different lessons.**

IMPORTANT (1)
EACH TEST HAS SECTIONS THAT YOU COMPLETE
BUT
ONLY DO **ONE TEST** IN A LESSON.

IMPORTANT (2)
YOU MUST **NOT TURN OFF YOUR COMPUTER** OR CLICK ON ANYTHING **UNTIL THE WHOLE TIME OF THE TEST HAS FINISHED**

G half timetable

27-Nov		30-Nov		01-Dec		02-Dec	
2Fri:4		**1Mon:3**		**1Tue:4**		**1Wed:3**	
7r/Fr1	DT4	7r/Ar4	DT4	7r/En1	DT4	7r/Dr2	DT4
AP	31	AB3	25	ST2	26	CK2	25
Fr		Ar		En		Dr	
7r/Fr2	ICT4*	7r/Gg2	DT3i*	7r/En2	DT3i*	7r/It1	DT3i*
HS	32	ZLL	25	OT	25	CJT	26
Fr		Gg		En		It	
7r/Fr3	ICT3*	7r/Hi1	ICT3	7r/En3	ICT3	7r/Sc3	ICT3
GH	32	NRC	26	DB2	25	SS	25
Fr		Hi		En		Sc	
7r/Ig1	Dt3*	7r/Hi3	ICT4	7r/En4	ICT4	7r/Sc4	ICT4
ACP	6	NKW	25	FS	25	EG	25
Ig		Hi		En		Sc	

R half timetable

30-Nov			01-Dec			02-Dec			03-Dec		
1Mon:1			**1Tue:1**			**1Wed:4**			**1Thu:3**		
7g/Da4	DT4		7g/En1	DT4		7g/It2	DT4		7g/Fr1	DT4*	
Kl		25	ST2		25	SM2		26	AP		31
Da			En			It			Fr		
7g/It3	DT3i*		7g/En2	DT3i*		7g/Mu4	DT3i*		7g/Fr2	ICT4	
HF		25	DB2		26	CJE		25	HS		30
It			En			Mu			Fr		
7g/Mu2	ICT3		7g/En3	ICT3		7g/Sc1	ICT3		7g/Fr3	ICT3*	
BF		26	VJL		25	GW		25	GH		31
Mu			En			Sc			Fr		
7g/Sc1	ICT4		7g/En4	ICT4		7g/Sc3	ICT4		7g/Ig1	DT3i*	
HR		25	OT		25	EG		25	ACP		9
Sc			En			Sc			Ig		

*

To summarise:

- You will go to your normal lesson room. Have a reading book with you .
- Your teacher will take you to an ICT computer room.
- You will put in your unique code in the website. This will be given to you.
- You will put on some headphones.
- Their will be some practice questions which you can have a go at.
- Your test will start and you will have time to complete it.
- If you finish in time you can check your answers.
- Don’t forget your reading book! Do your best!